Name _____

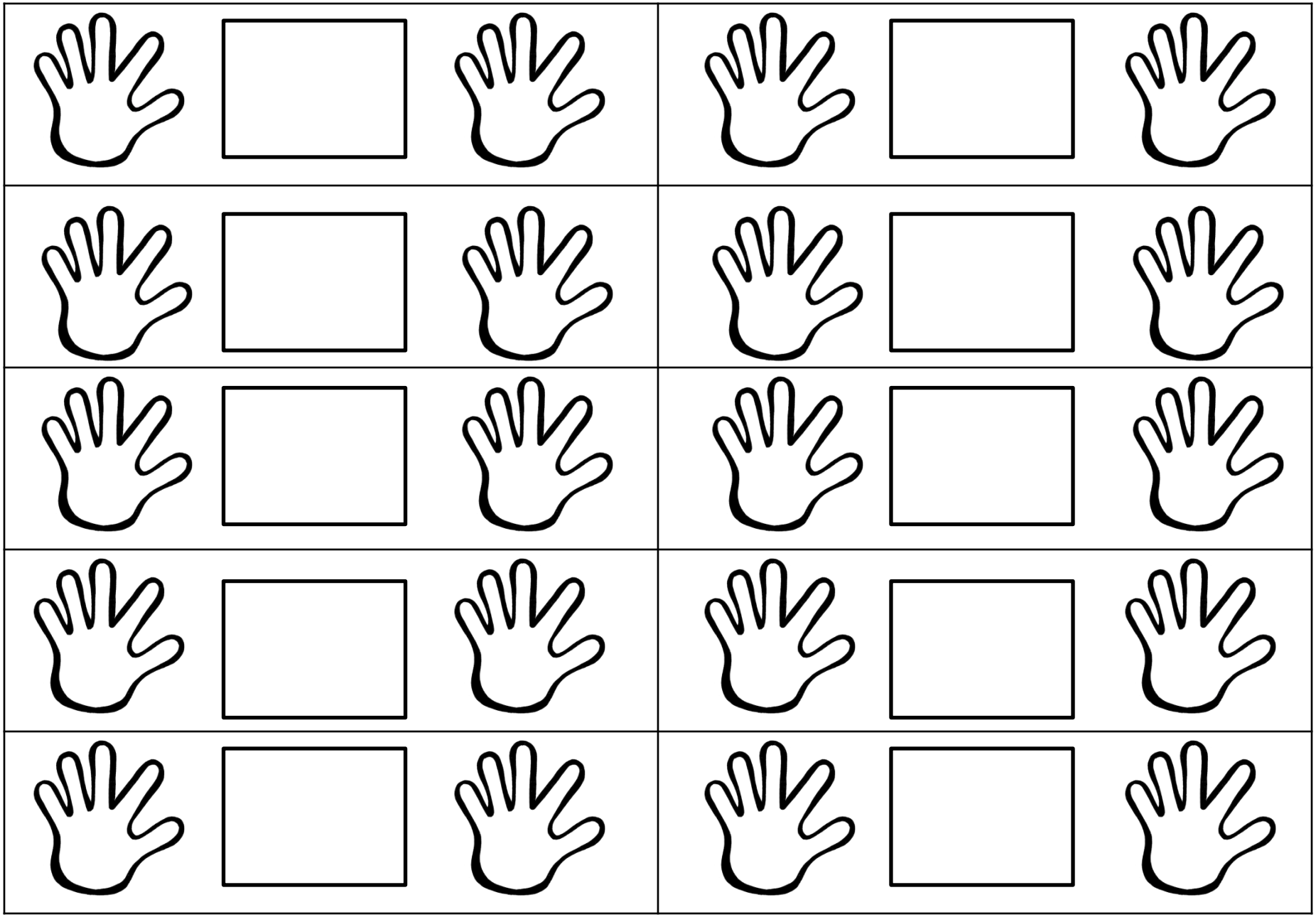

Graphics: Creative Clips

Grab a handful of cubes and place them on your mat. Grab another handful of cubes and place them on the other hand. Write the number on your sheet and use < > = to show which is more.